KS2 SATs

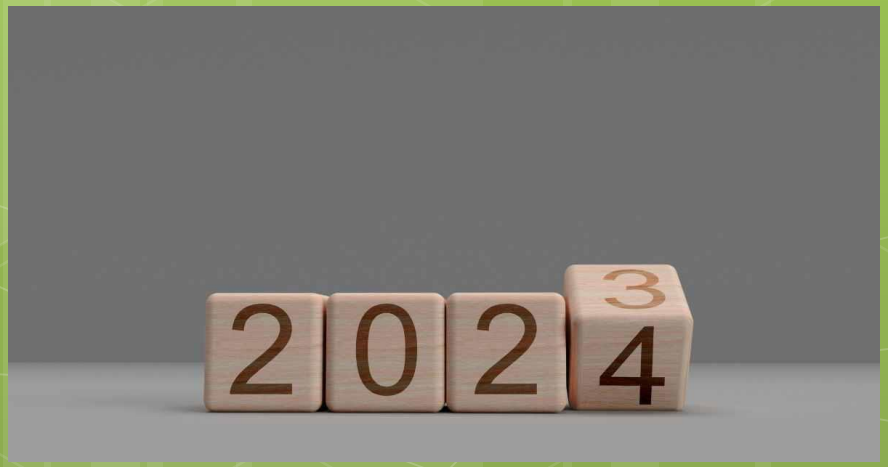

Year 6 SATs

Aims

- To share sample test materials
- To help you to prepare your children

KS2 SATs 2024

- At the end of Year 6, all pupils are assessed in English - Reading, English - Writing, Mathematics, Grammar and Science using the Teacher Assessment Frameworks.

- The SATs (The Standard Assessment Tests) are used to assess the progress of every individual against national standards and support teachers' judgements.

- Writing and Science is assessed using evidence collected throughout Year 6. There is no Year 6 SATs writing or science test.

Assessment and Reporting

- From 2016 the government have directed schools to report whether children are:
- Working towards the expected standard (Below)
- Working at the expected standard (Average)
- Working at greater depth within the expected standard (Above average)
- We get this information from a scaled score provided by the assessments that are carried out.

Key Dates

Date	Subject	Test Paper
Monday 12th May	English Grammar, Punctuation and Spelling	Paper 1: Questions Paper 2: Spelling
Tuesday 13th May	English Reading	English Reading
Wednesday 14th May	Mathematics	Paper 1: Arithmetic Paper 2: Reasoning
Thursday 15th May	Mathematics	Paper 3: Reasoning

The Tests

- Key Stage 2 SATs take place nationally in the week commencing 12th May 2024

- Statutory tests will be administered in the following subjects:
  - Punctuation and Grammar (45 minutes)
  - Spelling (Approximately 15 minutes)
  - Reading (1hr)
  - Mathematics
  - Paper 1: Arithmetic (30 minutes)
  - Paper 2: Reasoning (40 minutes)
  - Paper 3: Reasoning (40 minutes)

- All SATs tests are sent off and externally marked.

Specific arrangements for SATs

- Children with additional needs (who have similar support as part of day-today learning in school) may be allotted specific arrangements, including:
- Additional (extra) time
- An adult to scribe (write) for them
- An adult to read for them.
- If a child has an EHCP and we deem they cannot access the test, we can disapply them but this only applies to children with an EHCP.

Grammar, Punctuation & Spelling

- A spelling test is administered containing 20 words, which lasts approximately 15 minutes.
- A separate test is given on grammar and punctuation. This test lasts for 45 minutes and requires short answer questions including some multiple choice.
- Marks for these two tests are added together to give a total for grammar, punctuation and spelling.

Sample Questions - Grammar, Punctuation and Spelling Paper 1

1. The dragon is an imaginary _____.
2. There was _____ food for everyone.
3. My little brother is in _____ class.
4. Playing in the snow made my fingers _____.
5. We learned how to do _____ in mathematics.
6. Charlie _____ with relief.
7. _____ is easier with a compass.
8. Khalid was a _____ boy.
9. Gran _____ us a snack when we arrived.
10. Do your stretches so you don't pull a _____.

Sample Questions - Grammar, Punctuation and Spelling Paper 2

7 Write the **contracted form** of the underlined words in the box.

That decision <u>does not</u> seem fair.

↓

[ ]

1 mark

8 Tick the sentence that must end with a **question mark**.

Tick **one**.

Next week, I'll ask about joining the library [ ]

Please ask the librarian if you need any help [ ]

I asked for a joke book, but there were none [ ]

Sample Questions - Grammar, Punctuation and Spelling Paper 2

13 Tick one box to show which part of the sentence is a **relative clause**.

The table which is made of oak is now black with age.

☐ ☐ ☐ ☐

1 mark

14 Tick the option that shows how the underlined words are used in the sentence.

My baby brother was born in the hospital <u>where my father works</u>.

Tick **one**.

- as a preposition phrase ☐
- as a relative clause ☐
- as a main clause ☐
- as a noun phrase ☐

1 mark

Sample Questions - Grammar, Punctuation and Spelling Paper 2

15 Tick one box in each row to show how the **modal verb** affects the **meaning** of the sentence.

Sentence	Modal verb indicates **certainty**	Modal verb indicates **possibility**
It will be very cold tomorrow.		
John might have missed the train.		
Ann can speak six languages.		
You could finish your work by the end of the lesson.		

1 mark

Reading

- The reading test consists of a single test paper with three reading texts. Children are given 60 minutes in total, which includes reading the texts and answering the questions.
- A total of 50 marks are available.
- Questions are designed to assess the comprehension and understanding of a child's reading.
- During the reading paper, a child's inference and deduction skills are thoroughly tested. They will also be expected to answer questions on authorial choices: explaining why an author has chosen particular vocabulary, grammar and text features.
- Some questions are multiple choice or selected response; others require short answers and some require an extended response or explanation.

Sample Questions - Reading

How does the information on page 6 make it sound easy to be a star spotter?

Give **two** ways.

1. _____

_____

2. _____

_____

2 marks

Tick **true** or **false** in the following table to show what you should do when spotting shooting stars.

	True	False
Take warm clothes, a blanket, a pillow and a torch.		
Stay close to town.		
Point your torch up to the sky.		
You must have binoculars.		

Sample Questions - Reading

20 *Into your pitiful shell, so brittle and thin*

In this line, the word *brittle* is closest in meaning to…

Tick **one**.

- shiny. ☐
- soft. ☐
- delicate. ☐
- rough. ☐

1 mark

21 Explain **two** things that the words *emerald scrap* suggest about the frog.

_____

_____

_____

2 marks

Sample Questions - Reading

The iguanodons are described as *inoffensive brutes…*

Look at the paragraph beginning: *I do not know how long…* (page 8).

Explain how the descriptions of the iguanodons in this paragraph support the idea that they were both *inoffensive* and *brutes*.

Use evidence from the text to support your answer.

3 marks

Mathematics

- Children will sit three tests: Paper 1, Paper 2 and Paper 3.
- Paper 1 is for arithmetic lasting for 30 minutes, covering calculation methods for all operations, including use of fractions, percentages and decimals. Questions gradually increase in difficulty.
- Paper 2 and 3 cover problem solving and reasoning, each lasting for 40 minutes.
- Pupils will still require calculation skills but will need to answer questions in context and decide what is required to find a solution.

Sample Questions - Maths Paper 1: Arithmetic

$$\begin{array}{r} 678 \\ \times \quad 54 \\ \hline \end{array}$$

2 marks

$17 \times 1\frac{1}{2} =$

Sample Questions - Maths Paper 1: Arithmetic

$20 - 4 \times 2 =$

1 mark

$\frac{2}{5} \div 2 =$

Sample Questions - Maths Paper 2 & 3: Reasoning

Primary Tools.

Here is a number written in Roman numerals.

CXV

Write the number in figures.

1 mark

What number is halfway between 1.4 and 2.1?

1 mark

Sample Questions - Maths Paper 2 & 3: Reasoning

15

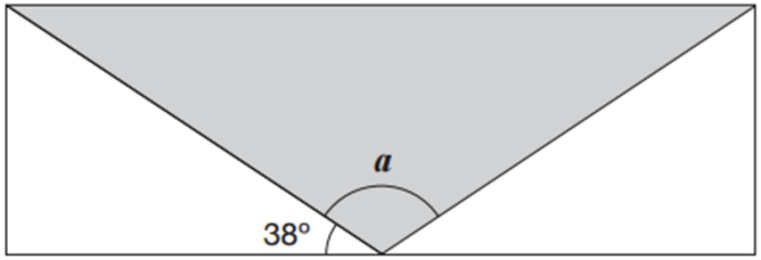

A shaded **isosceles** triangle is drawn inside a rectangle.

Not to scale

Calculate the size of angle a.

Show your method

a is ____ °

2 marks

Sample Questions - Maths Paper 2 & 3: Reasoning

16 Large pizzas cost £8.50 each.

Small pizzas cost £6.75 each.

Five children together buy one large pizza and three small pizzas.

They share the cost equally.

How much does each child pay?

Show your method

£

2 marks

How to help your child

- First and foremost, support and reassure your children that there is nothing to worry about and they should always try their best. Praise and encourage!
- Ensure your child has the best possible attendance
- Support your child with any home learning tasks
- Reading, spelling and arithmetic (e.g. times tables) are always good to practise
- Talk to your child about what they have learnt at school and what book(s) they are reading
- Make sure your child has a good sleep and a healthy breakfast every morning!

Questions

- If you have any further questions or would like anything clarifying, please email a member of the Year 6 team or SLT on:

- office@charvilleacademy.org